## Worksheet

## CLASS - III Mathematics – Fractions

---

**Write the Fraction of the given figures:**

| | | |
|---|---|---|
| | | |
| 1. | 2. | 3. |
| | | |
| 4. | 5. | 6. |
| | | |
| 7. | 8. | 9. |
| | | |
| 10. | 11. | 12. |

CODEX EDUCATION

©All right reserved by the Codex Education (INDIA)

**Worksheet**
**CLASS - III Mathematics – Fractions**
**[Answer]**

---

1. 3636

2. 1313

3. 2323

4. 4646

5. 5656

6. 2424

7. 1212

8. 210210

9. 424424

10. 516516

11. 3434

12. 2424

CODEX EDUCATION

©All right reserved by the Codex Education (INDIA)