Telling time Worksheet

Draw the hands on the clock.

1 a. 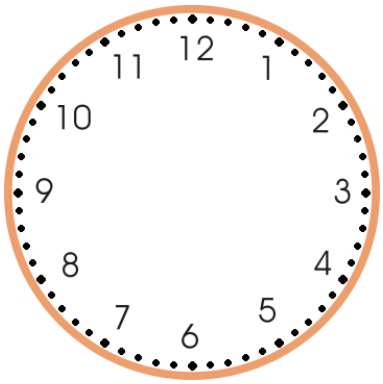 8:30	**1 b.** 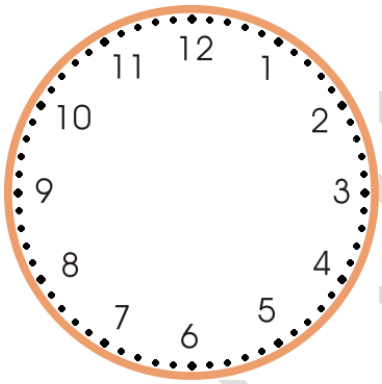 1:00
2 a. 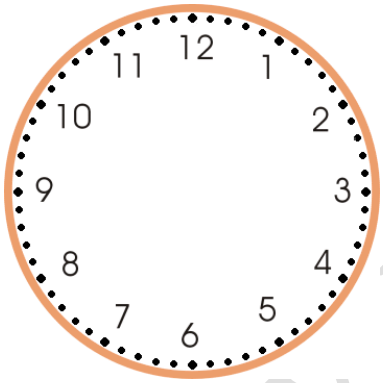 5:30	**2 b.** 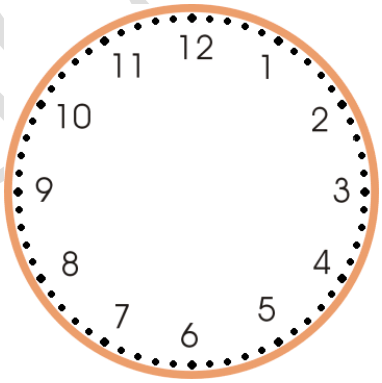 8:00
3 a. 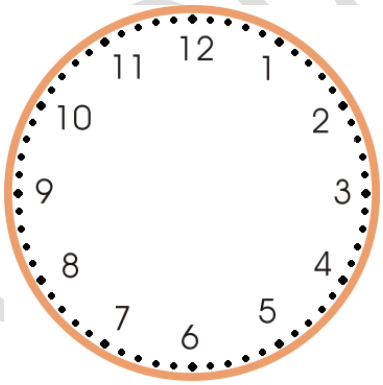 11:30	**3 b.** 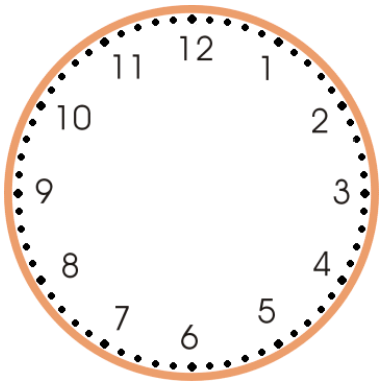 3:00

CODEX EDUCATION

©All right reserved by the Codex Education (INDIA)

Answer Key

1 a. 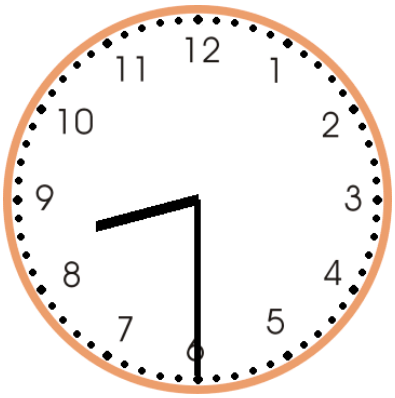 8:30	**1 b.** 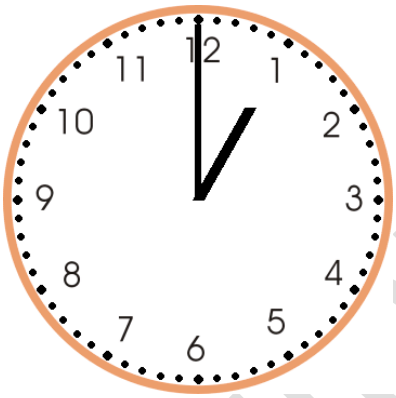 1:00
2 a. 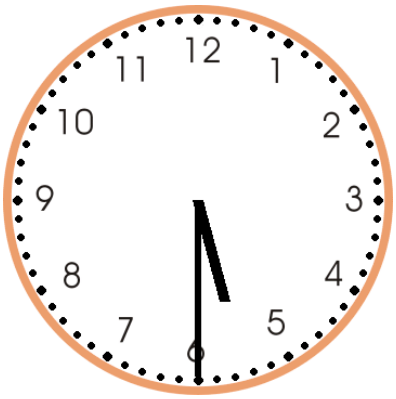 5:30	**2 b.** 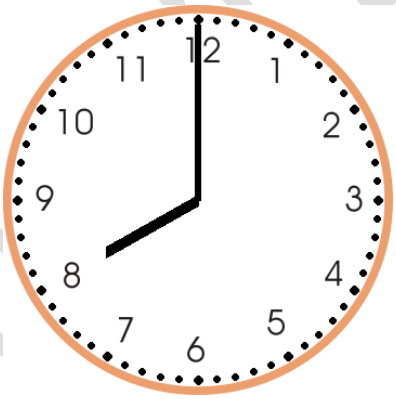 8:00
3 a. 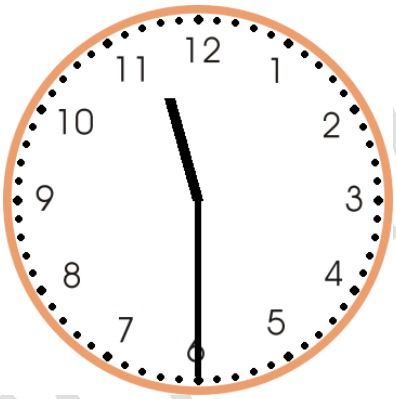 11:30	**3 b.** 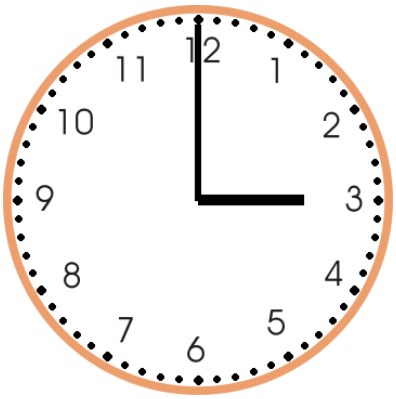 3:00

©All right reserved by the Codex Education (INDIA)